Libris.RO
Respect pentru oameni și cărți

În grădina cu flori

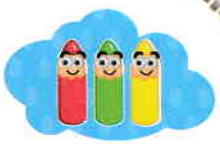

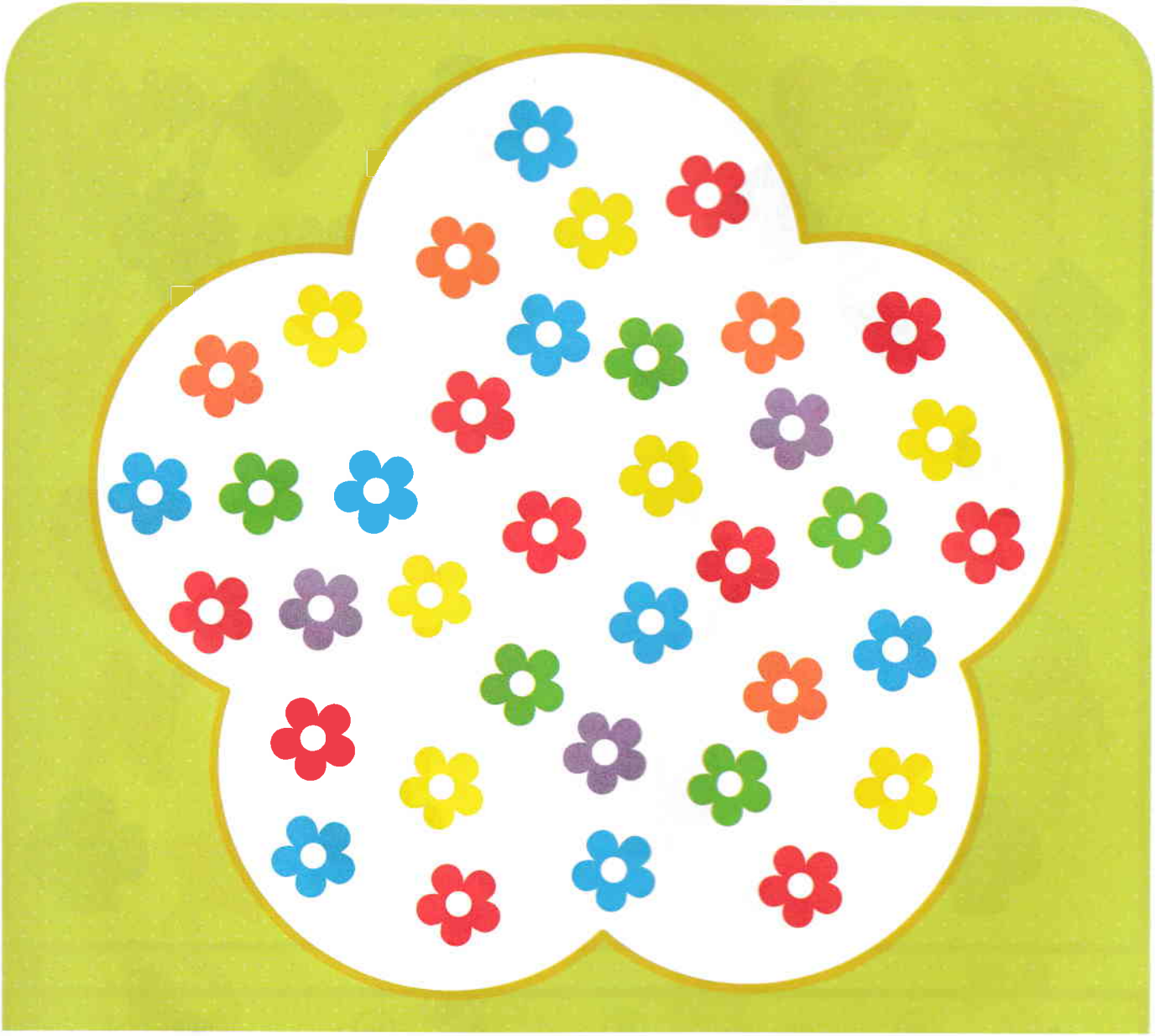

Numără câte flori sunt de fiecare culoare și trece rezultatele în chenarele din josul paginii.

= ☐ = ☐ = ☐ = ☐ = ☐ = ☐

Libris.RO
Respect pentru oameni și cărți

Forme colorate

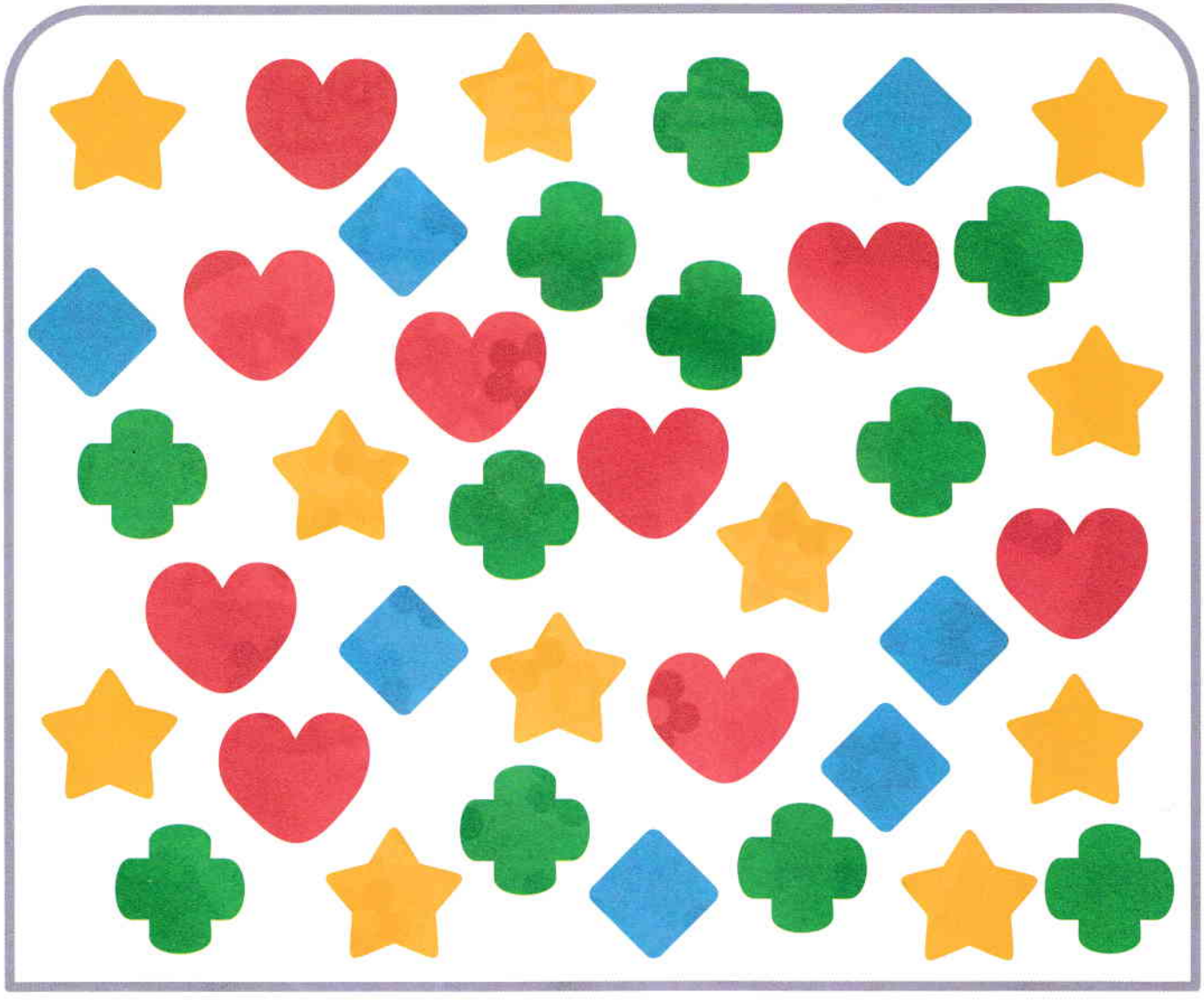

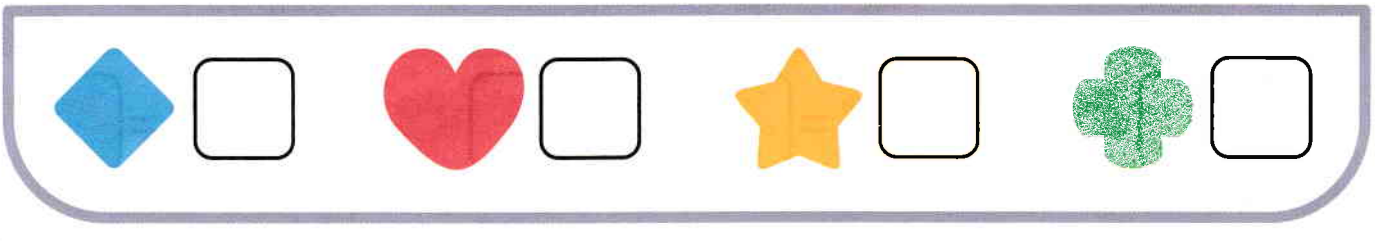

Numără câte forme sunt din fiecare fel
și scrie rezultatele în chenarele din josul paginii.

Libris.RO
Respect pentru oameni și cărți

Animale drăguțe

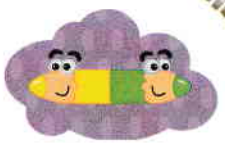

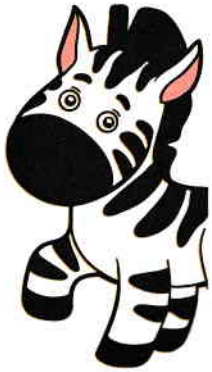

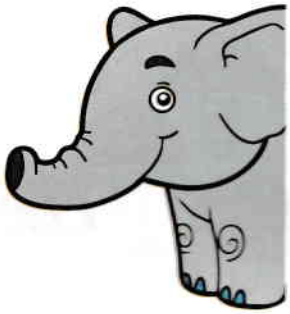

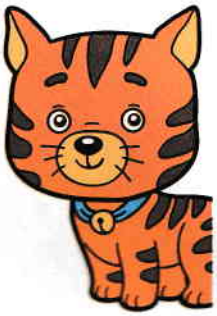

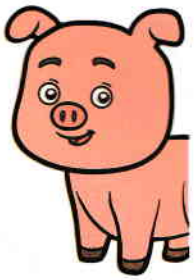

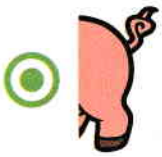

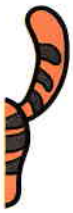

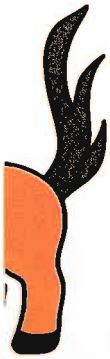

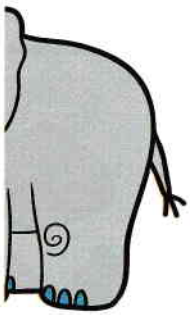

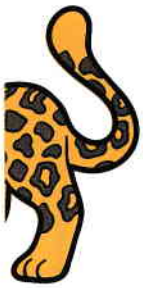

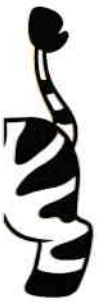

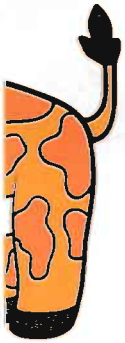

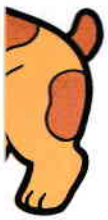

Care este partea din spate a animăluţelor din imagine?
Unește punctele potrivite de lângă desene.

Libris.RO
Respect pentru oameni și cărți

Să numărăm!

Numără desenele din fiecare chenar,
apoi colorează căsuţa care conţine răspunsul corect.

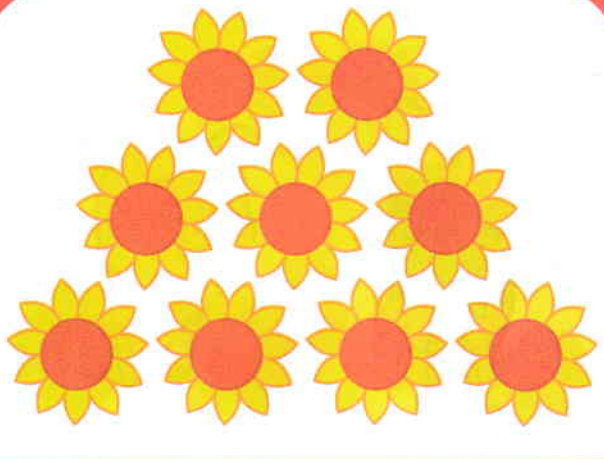

9	11	10

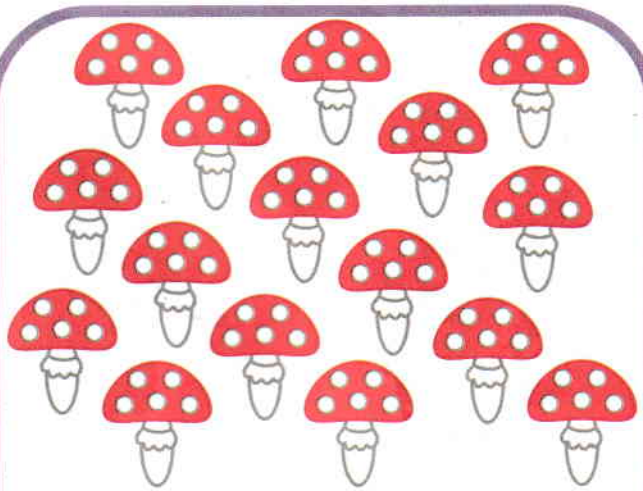

13	16	15

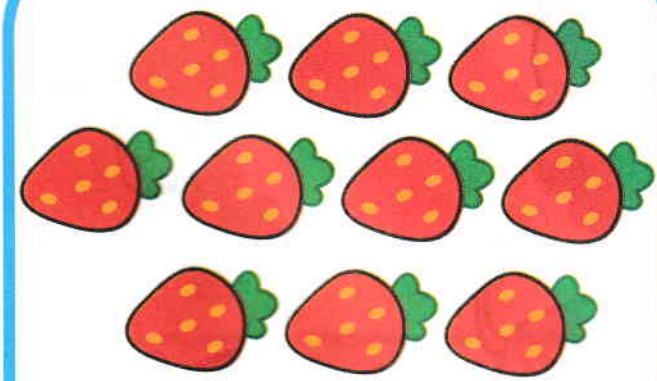

12	9	10

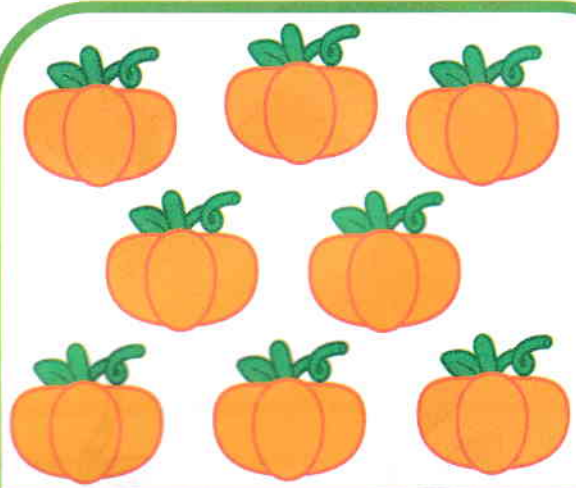

12	16	8

Libris.RO
Respect pentru oameni și cărți

Flori în ghivece

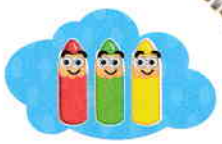

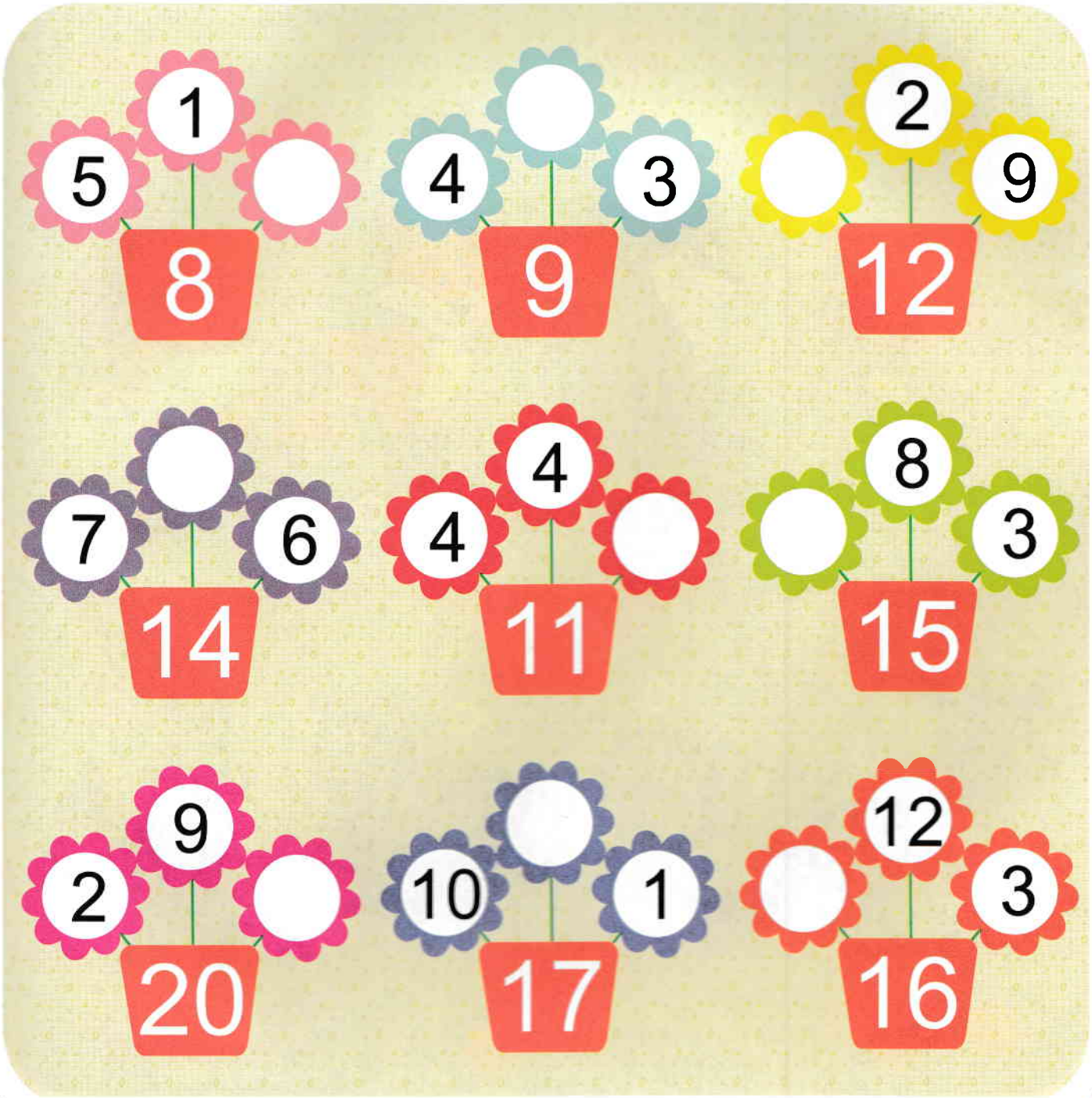

Ce număr trebuie trecut pe floarea cu mijlocul alb pentru ca suma celor trei numere să fie cea de pe ghiveci?

Libris.RO
Respect pentru oameni și cărți

Animale sălbatice

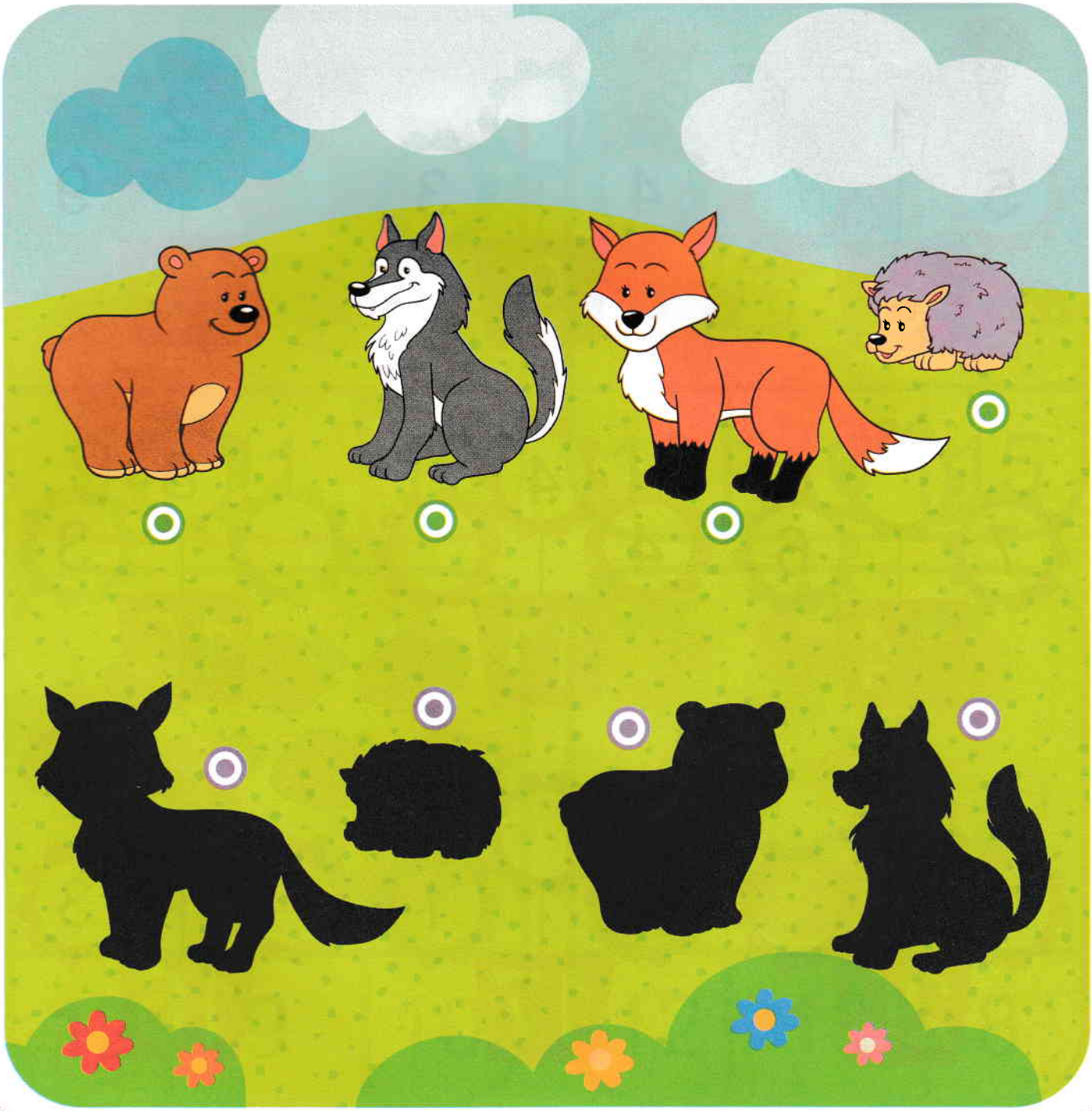

Găsește umbra fiecărui animal,
apoi unește punctele de lângă ele în mod corespunzător.

Libris.ro
Respect pentru oameni și cărți

Mărgele din inimioare

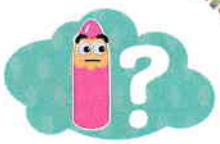

Fiecare șirag de mărgele conține inimioare colorate după o logică dată. Colorează inimioarele albe în culorile potrivite acestor reguli.