Libris.ro
Respect pentru oameni și cărți

0 1 2 3 4 5 6 7 8 9 10 11 12 13 14 15 16 17 18 19 20

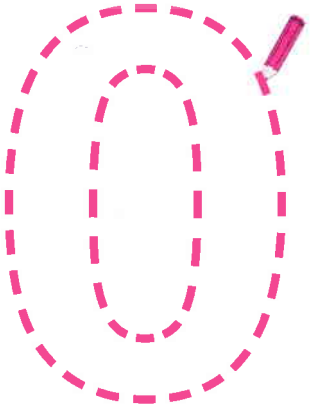

Omida a mâncat câteva frunze. Scrie în casetă câte i-au rămas. Colorează omida.

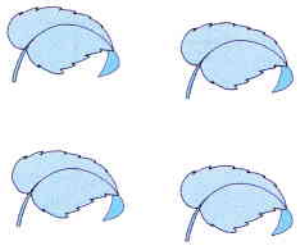

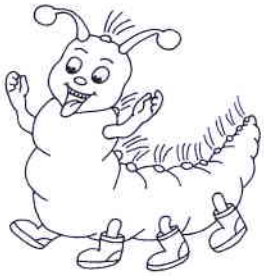

Libris.RO
Respect pentru oameni și cărți

0 1 2 3 4 5 6 7 8 9 10 11 12 13 14 15 16 17 18 19 20

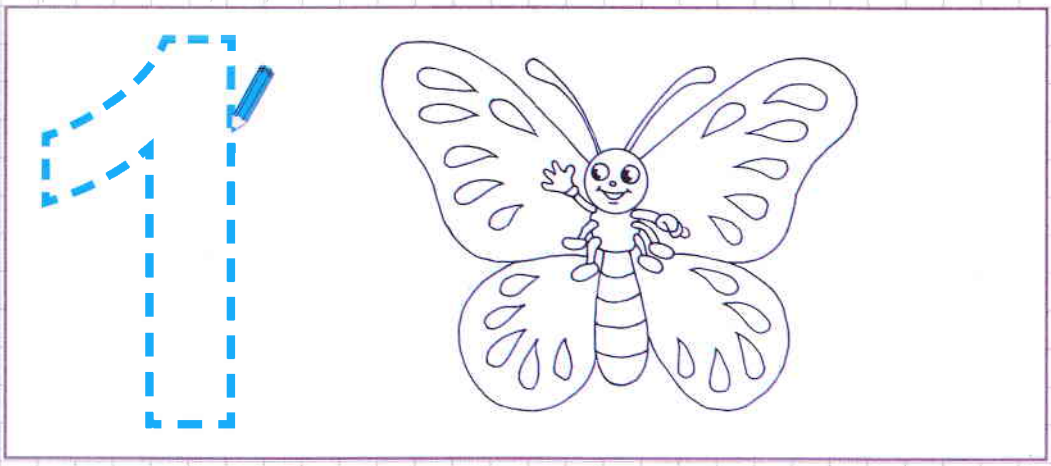

1 1 1 1 1 1 1 1 1 1 1 1 1 1 1

1 1 1 1 1 1 1 1 1 1 1 1 1 1 1

1 1 1 1 1 1 1 1 1 1 1 1 1 1 1

1 1 1 1 1 1 1 1 1 1 1 1 1 1 1

1 1 1 1 1 1 1 1 1 1 1 1 1 1 1

Compară cu >, <, =.

1 > 0

0 < 1

1 = 1

0 0

Calculează.

1 + 0 = 1

1 − 0 =

0 + 0 =

1 − 1 =

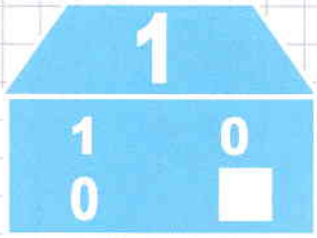

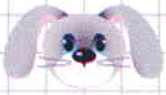

Formează numărul 1.

Libris.ro
Respect pentru oameni și cărți

0 1 2 3 4 5 6 7 8 9 10 11 12 13 14 15 16 17 18 19 20

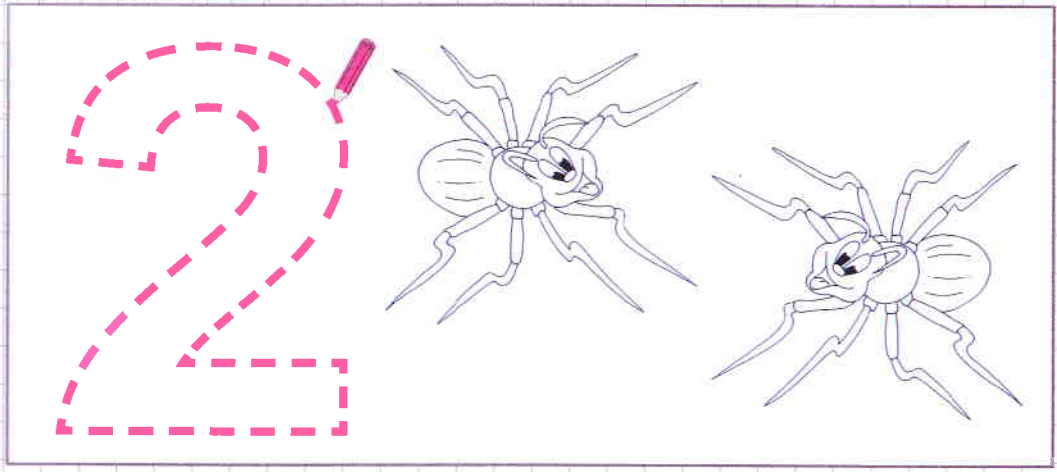

2 2 2 2 2 2 2 2 2 2 2 2 2 2 2

2 2 2 2 2 2 2 2 2 2 2 2 2 2 2

2 2 2 2 2 2 2 2 2 2 2 2 2 2 2

2 2 2 2 2 2 2 2 2 2 2 2 2 2 2

2 2 2 2 2 2 2 2 2 2 2 2 2 2 2

Compară cu >, <, =.

1 2

2 0

2 2

0 2

Calculează.

2 + 0 =

2 − 0 =

2 − 1 =

1 + 1 =

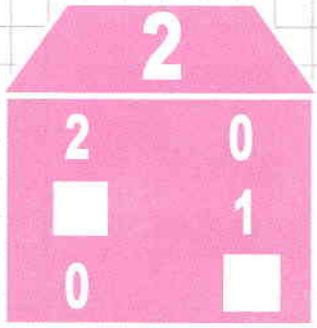

Formează numărul 2.